Math Worksheets

Name: _____

Date: _____

Count Vertices, Edges, and Faces

		Number of edges	Number of faces	Number of vertices
1)	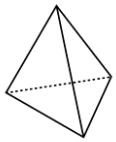	_____	_____	_____
2)	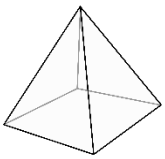	_____	_____	_____
3)	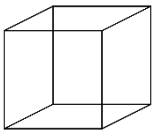	_____	_____	_____
4)	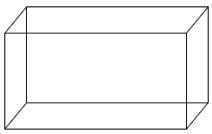	_____	_____	_____
5)	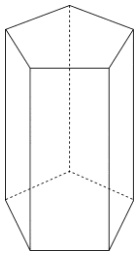	_____	_____	_____
6)	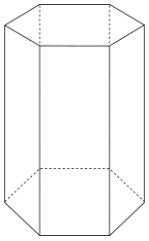	_____	_____	_____

… So Much More Online! Please visit: www.EffortlessMath.com

EffortlessMath

Math Worksheets

Name: _____

Date: _____

Answers

		Number of edges	Number of faces	Number of vertices
1)	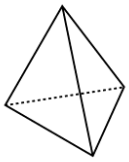	6	4	4
2)	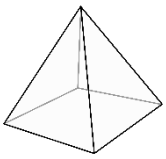	8	5	5
3)	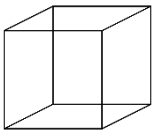	12	6	8
4)	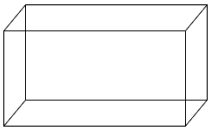	12	6	8
5)	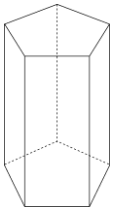	15	7	10
6)	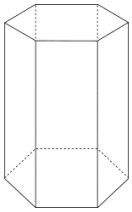	18	8	12

... So Much More Online! Please visit: www.EffortlessMath.com