EffortlessMath

Math Worksheet

Name: _____

Date: _____

Shapes

1.

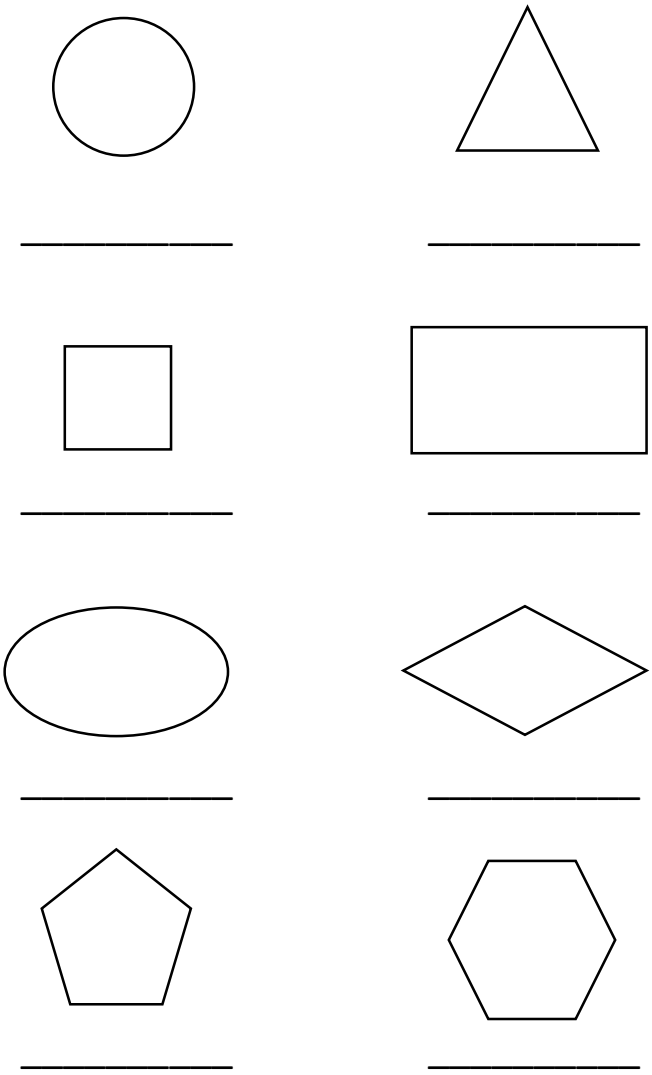

Write the name of the shapes.

EffortlessMath

Math Worksheet

Name: _____

Date: _____

1.

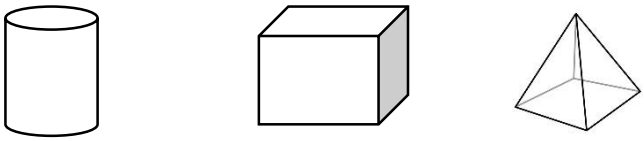

Circle the pyramid.

2.

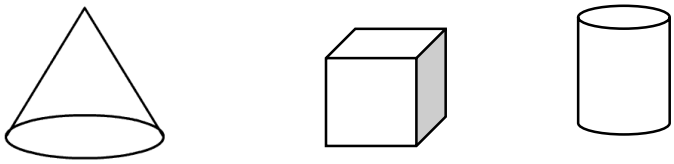

Which one is a cone?

3.

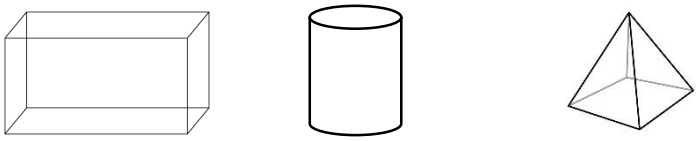

Which one is a rectangular prism?

4.

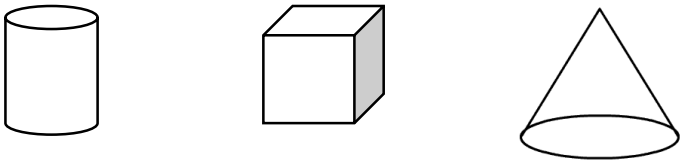

Which one is a cylinder?

… So Much More Online! Please visit: www.EffortlessMath.com